# Reproduction

## Question Paper 8

| | |
|---|---|
| **Level** | IGCSE |
| **Subject** | Biology |
| **Exam Board** | CIE |
| **Topic** | Reproduction |
| **Paper Type** | (Extended) Theory Paper |
| **Booklet** | Question Paper 8 |

**Time Allowed:** **62 minutes**

**Score:** **/51**

**Percentage:** **/100**

CHEMISTRY ONLINE
TUITION

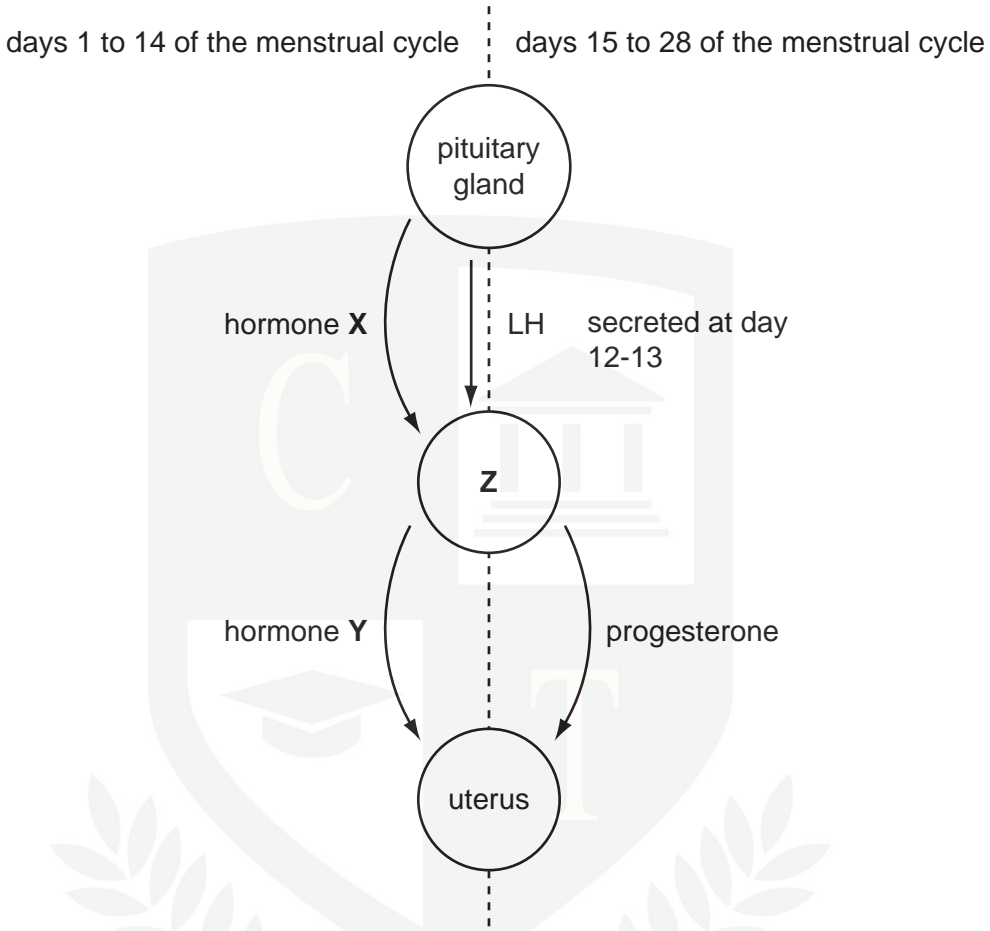

**Fig. 2.1**

1 The human menstrual cycle is controlled by four hormones. Fig. 2.1 is a diagram that shows the site of production and the target organs of these hormones.

**(a)** **(i)** Name hormones **X** and **Y**.

**X** .....

**Y** ..... [2]

**(ii)** Name organ **Z**.

..... [1]

**(b)** Describe the roles of progesterone during the menstrual cycle **and** during pregnancy.

.....

.....

.....

.....

.....

.....

..... [3]

**(c)** Many medical experts agree that breast-feeding of babies is better than bottle-feeding using formula milk.

State **two** advantages and **one** disadvantage of breast-feeding.

*advantage 1* .....

.....

*advantage 2* .....

.....

*disadvantage* .....

..... [3]

[Total: 9]

CHEMISTRY ONLINE
— TUITION —

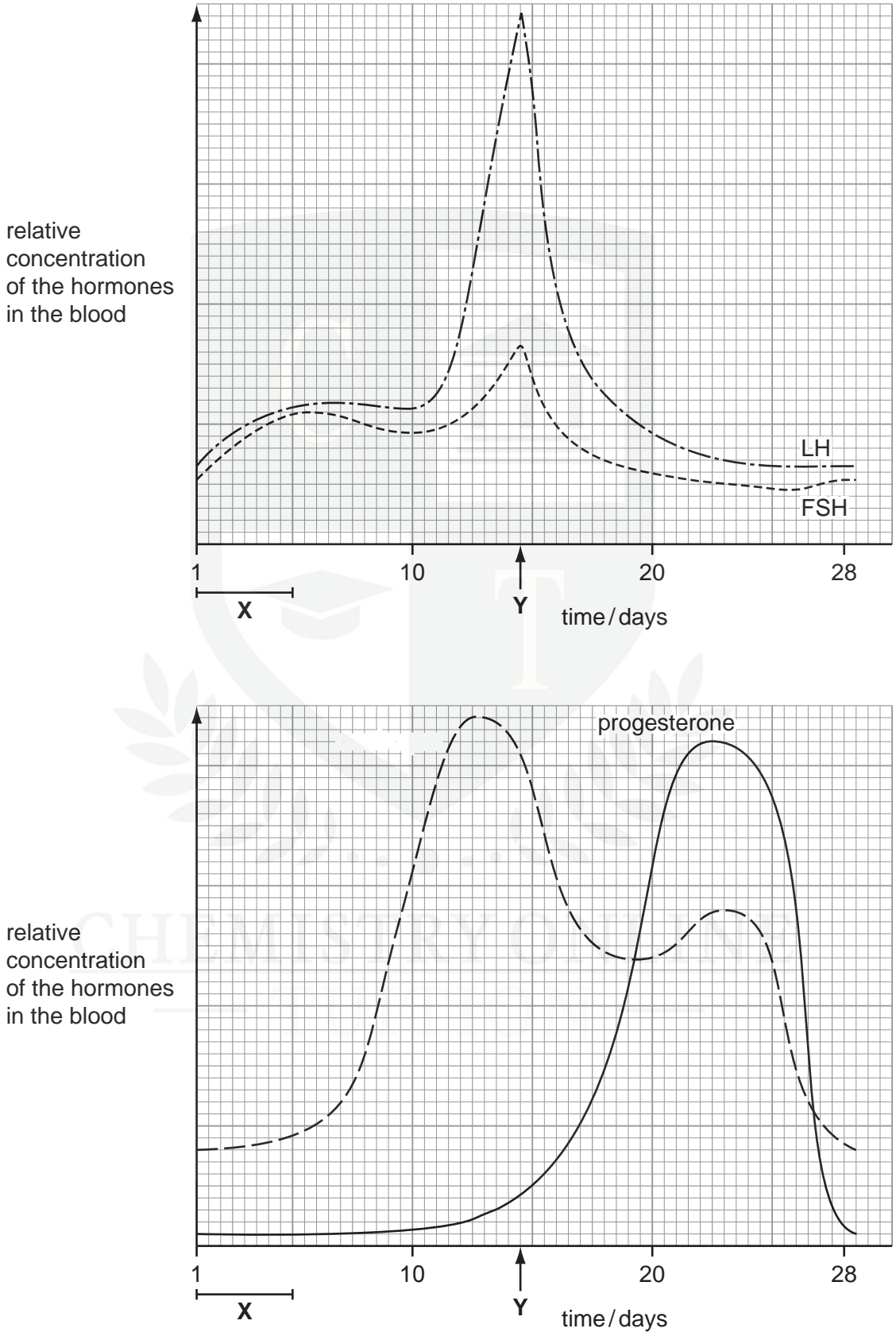

**Fig. 6.1**

2 Fig. 6.1 shows the changes in the concentrations of four hormones during one menstrual cycle.

**(a)** State what happens at **X** and at **Y** during the menstrual cycle.

**X** .....

**Y** ..... [2]

**(b)** Describe the roles of oestrogen in controlling the menstrual cycle.

.....

.....

.....

.....

.....

..... [4]

**(c)** Some women who cannot conceive may be treated with FSH.

**(i)** Describe how FSH is used as a fertility drug and how it may allow a woman to conceive.

.....

.....

.....

.....

..... [2]

**(ii)** Suggest **one** implication of using fertility drugs.

.....

.....

..... [1]

**(d)** Explain why it is important that FSH is **not** secreted during pregnancy.

.....

.....

.....

..... [2]

[Total: 11]

CHEMISTRY ONLINE
— TUITION —

3 A newspaper headline incorrectly stated, “The use of condoms can result in erectile dysfunction”.

Erectile dysfunction is a medical problem which results in problems with sexual intercourse.

Scientists are concerned that this incorrect statement could lead to an increase in HIV.

**(a)** Describe the process of sexual intercourse in humans.

.....

.....

..... [2]

**(b)** Condoms are used as one form of birth control.

**(i)** What name is used to describe this method of birth control?

..... [1]

**(ii)** Explain how a condom acts as a method of birth control.

.....

.....

..... [2]

**(c)** Some readers of the newspaper may believe the newspaper and stop using condoms during sexual intercourse.

**(i)** Explain how a decrease in the use of condoms may lead to an increase in the incidence of HIV.

.....

.....

..... [2]

**(ii)** State two ways by which a person who does not have sexual intercourse might still become infected with HIV.

1. .....

2. ..... [2]

**(iii)** Explain why the immune system is less effective in a person with HIV.

.....

.....

.....

.....

..... [3]

**(d)** Another sexually transmitted disease is gonorrhoea.

For this disease, state

**(i)** one sign or symptom,

.....

**(ii)** one effect on the body,

.....

**(iii)** the treatment.

.....

..... [3]

[Total: 15]

CHEMISTRY ONLINE
— TUITION —

**4**

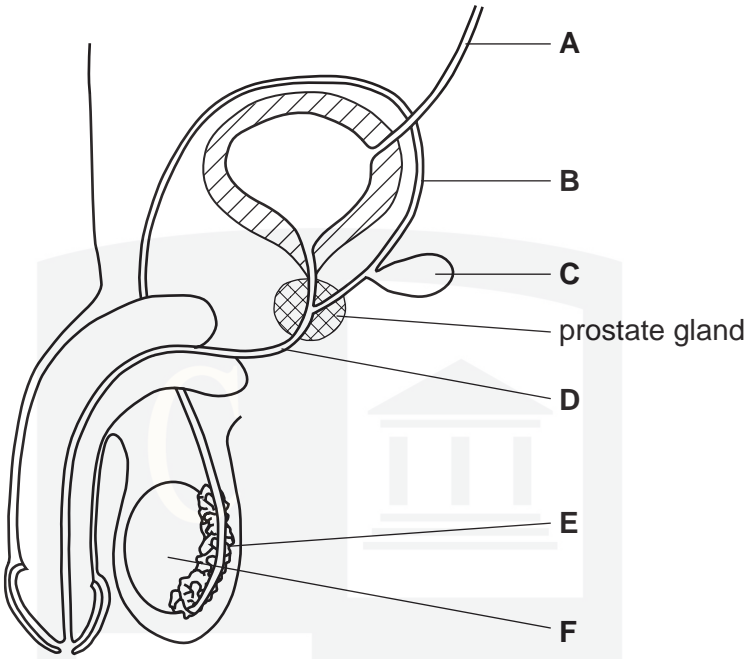

**Fig. 4.1**

Fig. 4.1 shows a diagram of a section through the male reproductive organs.

**(a)** Complete the table by using the labels from Fig. 4.1 to identify each of the structures described. The first has been done for you.

| **description of structure** | **label letter** |
|---|---|
| carries both urine and semen | **D** |
| where sperm are stored before ejaculation | |
| is cut or tied during a vasectomy | |
| produces fluid for sperm to swim in | |
| where meiosis occurs | |

[4]

**(b)** In older men the prostate gland often enlarges, reducing the diameter of tube **D**.

**(i)** State the name of tube **D**.

..... [1]

**(ii)** Suggest and explain why a reduction in the diameter of this tube may cause a problem.

.....

.....

..... [2]

**(c)** Some processes in the body involve the deliberate narrowing of structures.

Outline **one** situation in the body where there is a mechanism to reduce the diameter of a structure for a particular purpose.

State the effect of this reduction in diameter.

.....

.....

.....

..... [3]

CHEMISTRY ONLINE
— TUITION —

**(d)** Hormones can be used as a birth control mechanism and also to increase fertility. Describe the use of **named** hormones in

1. fertility drug

2. chemical methods of birth contro

.....

.....

.....

.....

.....

.....

.....

..... [6]

[Total: 16]

CHEMISTRY ONLINE
— TUITION —